Joc 1 Suma dins les figures (Solucions)

1

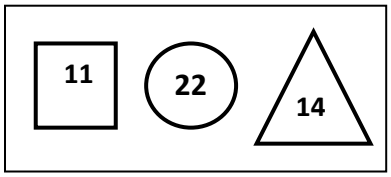

2

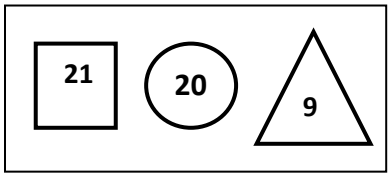

3

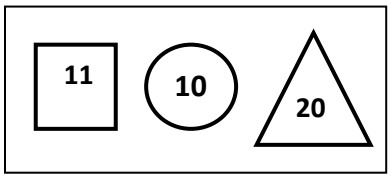

4

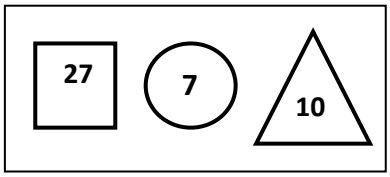

5

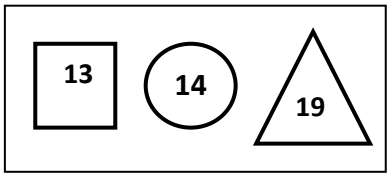

6

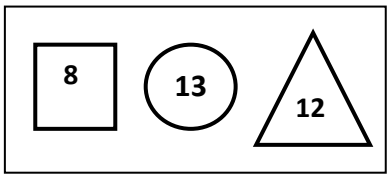

REPTE 1

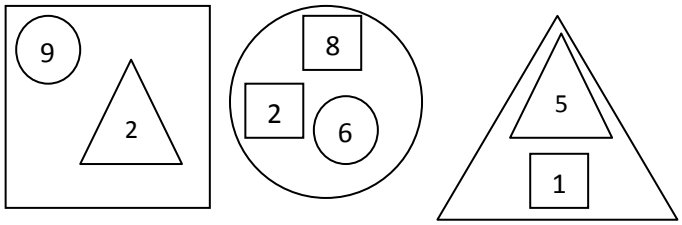

REPTE 2

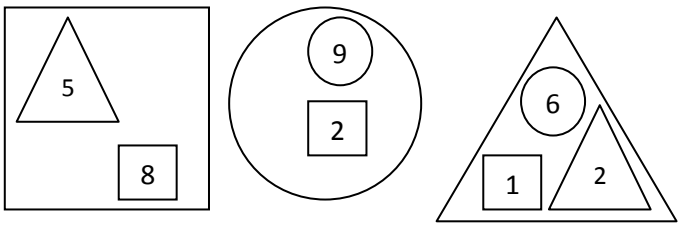

REPTE 3

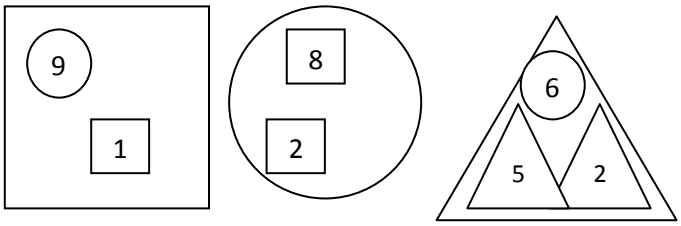

REPTE 4

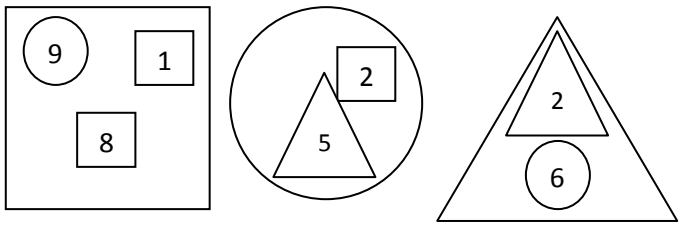

REPTE 5

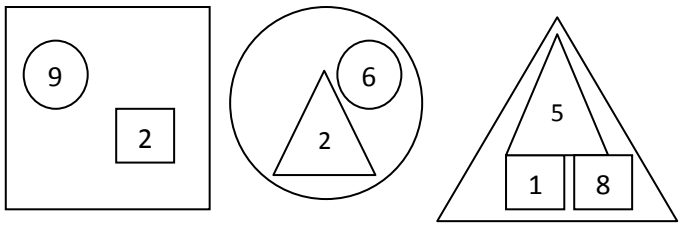

REPTE 6

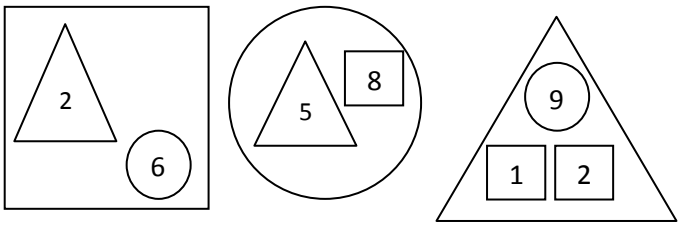

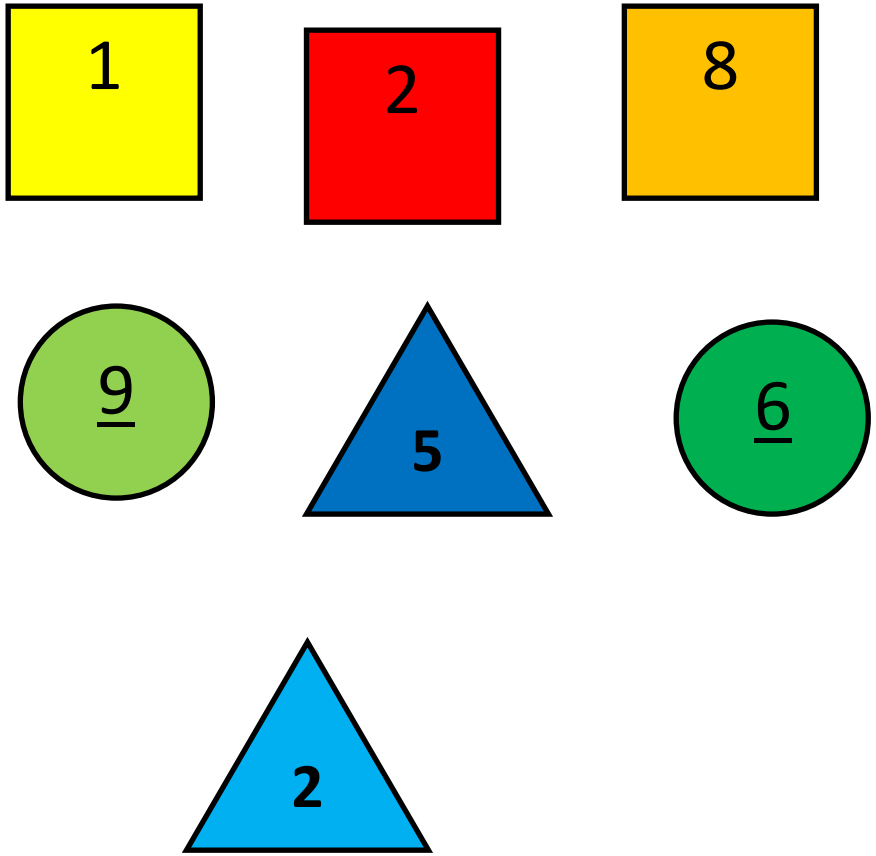
1
2
8
9
5
6
2

Joc "Suma dins les figures"

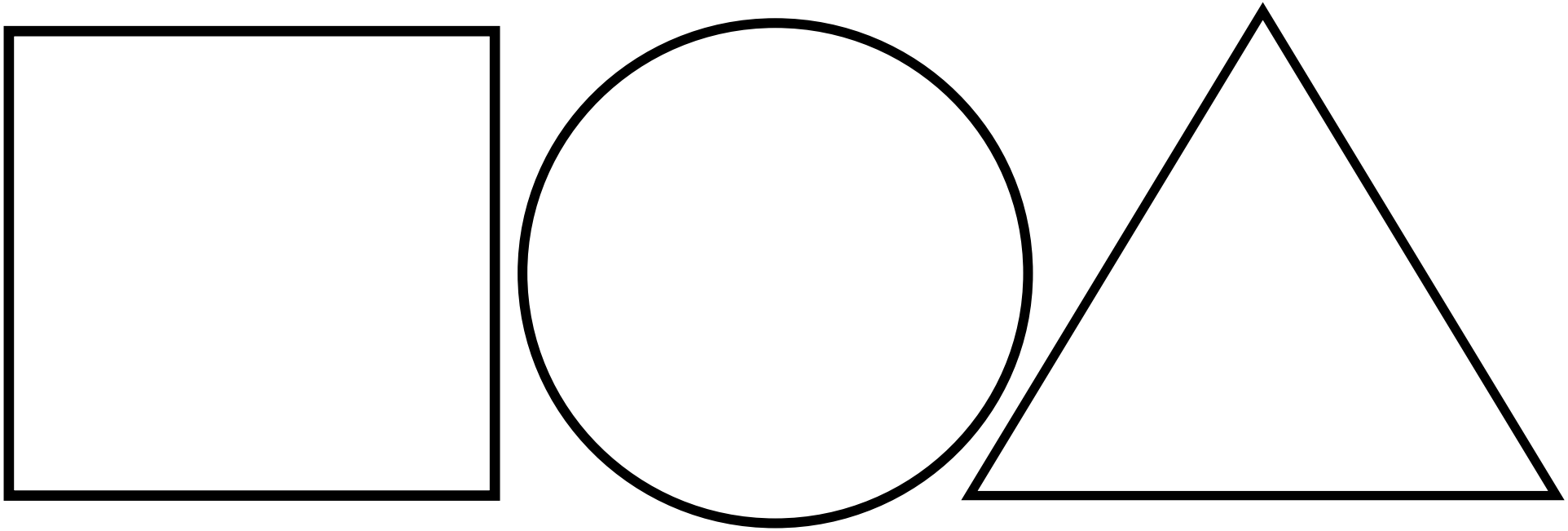

Per resoldre un repte cal **posar TOTES les fitxes dins de les tres formes** (quadrat, triangle i cercle) de forma que **en cadascuna la SUMA coincideixi** amb el **nombre del REPTE**.

ATENCIÓ: el *valor de cada fitxa es duplica si es posa en el forat que té la seva mateixa forma*.

REPTES

1	11	22	14	4	27	7	10
2	21	20	9	5	13	14	19
3	11	10	20	6	8	13	12